DAV NUPPL Public School

NUPPL Township, Ghatampur, Kanpur Nagar, UP - 209206

Class: UKG Assignment -5 Session: 2024-25

Name - _____ Roll No. _____ Date - _____

1.

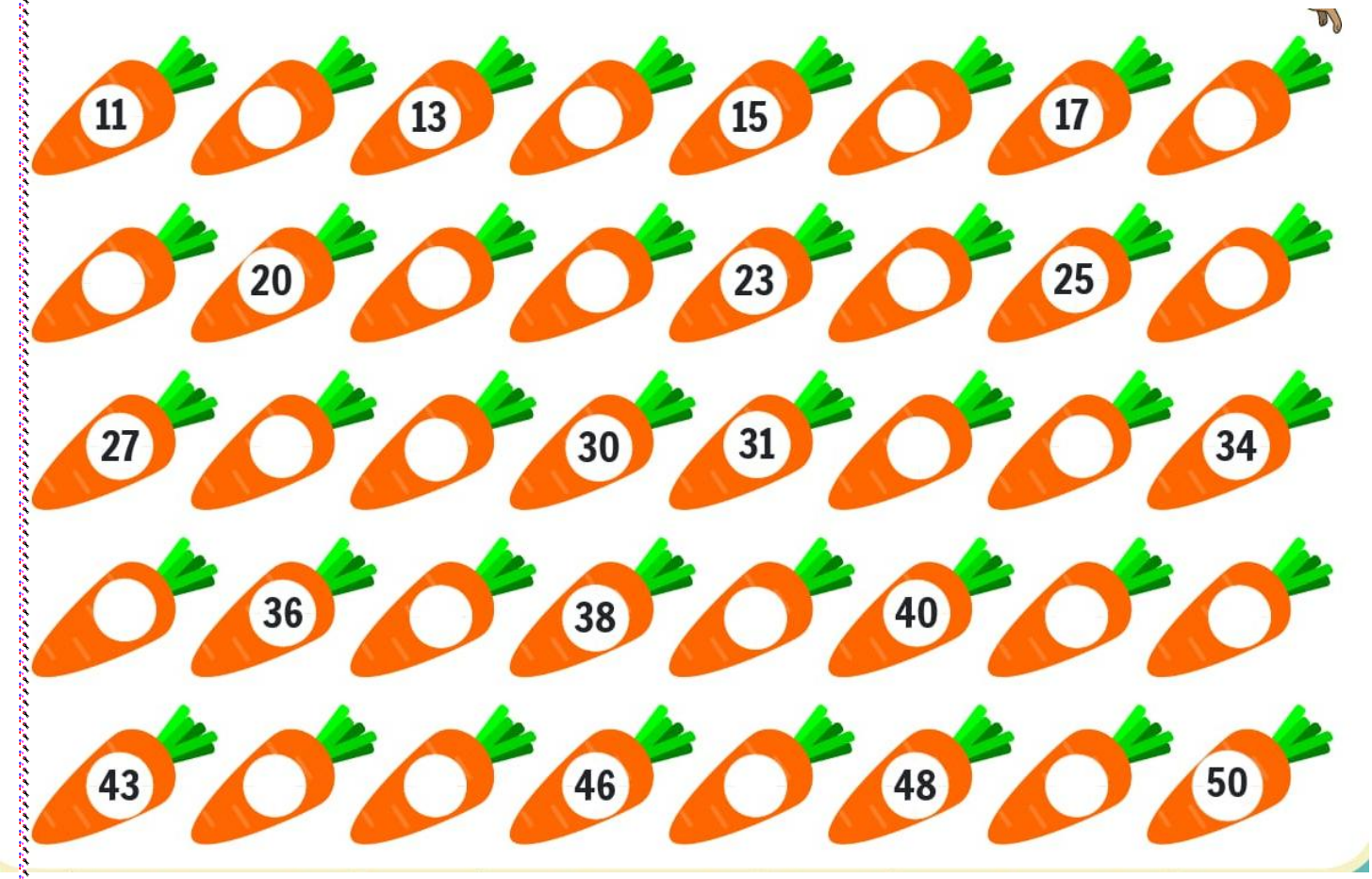

Fill in the Missing Numbers.

2.

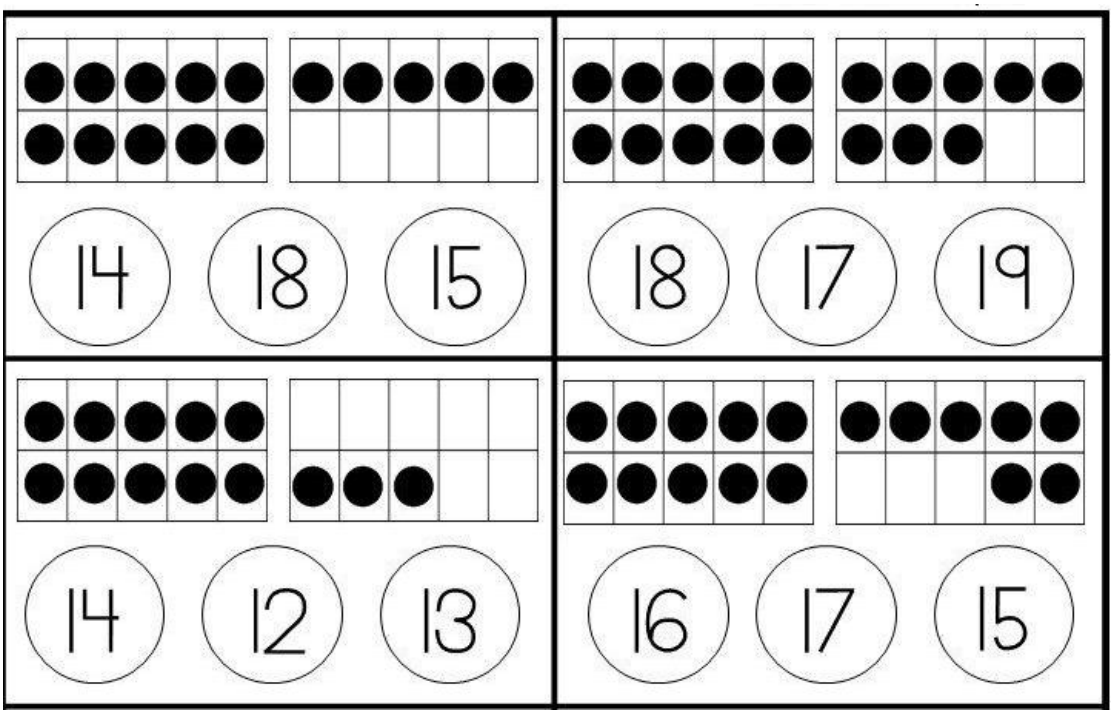

Count the beads and colour the Number.

3. What comes Just Before and After?

24	17
36	9
42	34
21	49
19	45

4. Colour the balls of the Abacus to show the numbers given below.

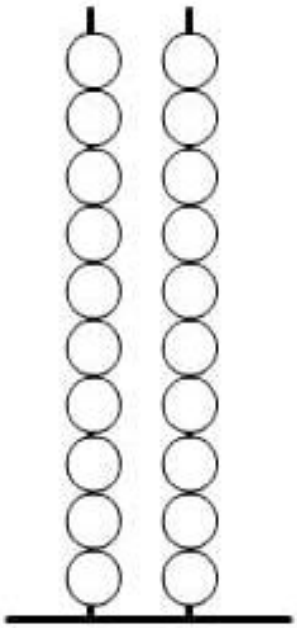

15

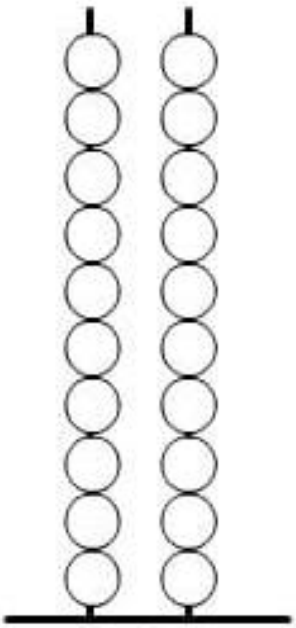

17

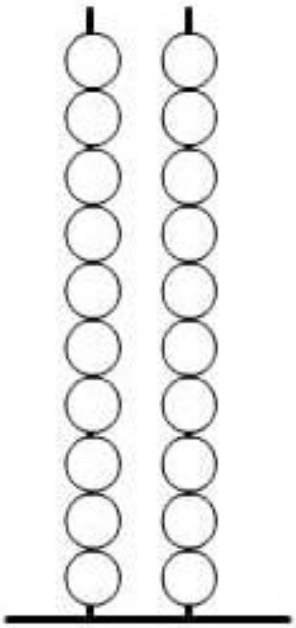

12

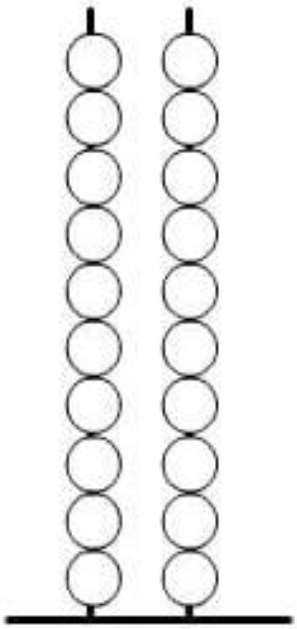

24

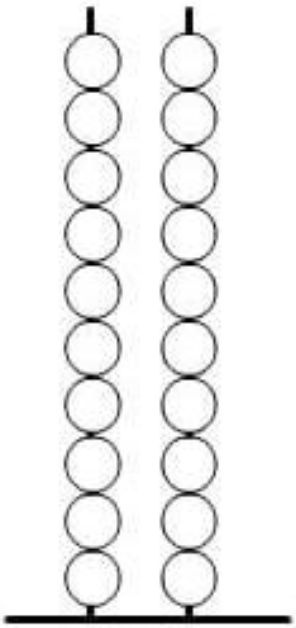

20

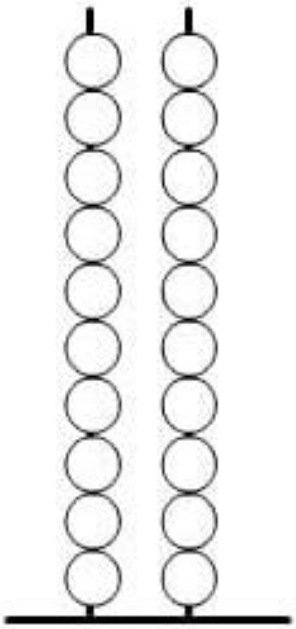

23

5. Tick the object which is Heavier.

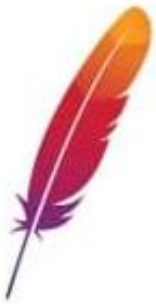

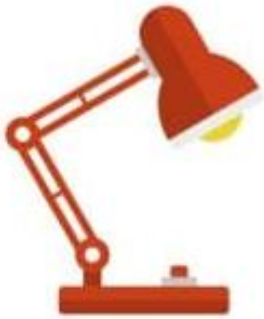

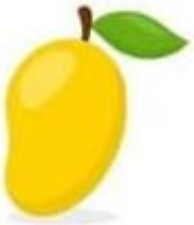

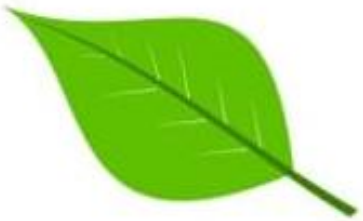

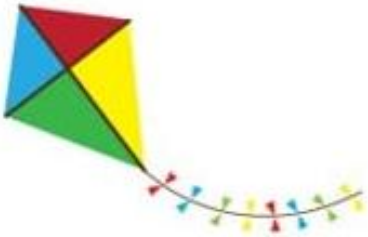

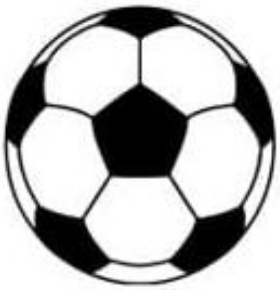

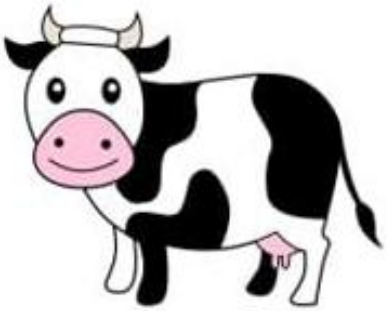

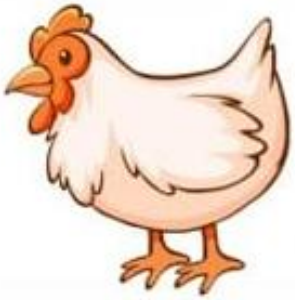

6. Add the following on Number Line.

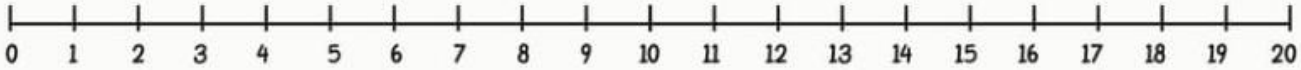

8 + 8 = ☐

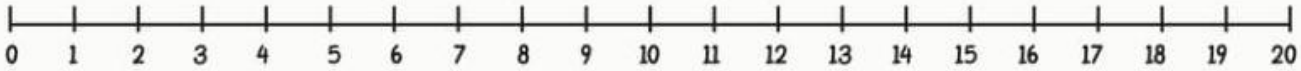

15 + 2 = ☐

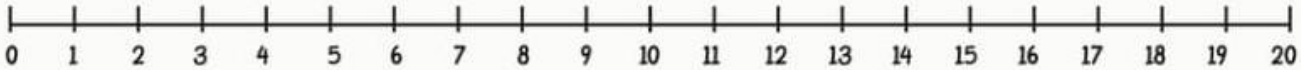

13 + 6 = ☐

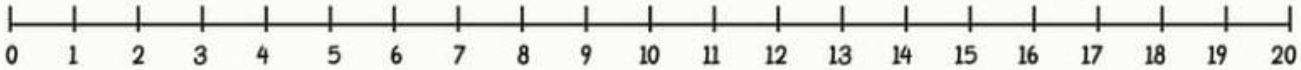

6 + 10 = ☐

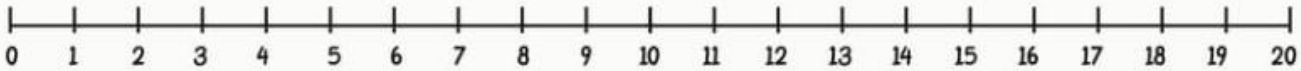

4 + 8 = ☐

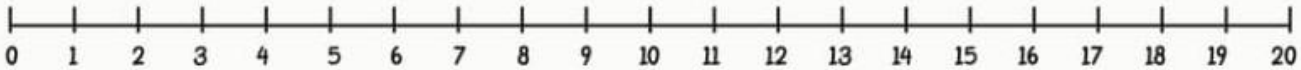

4 + 16 = ☐

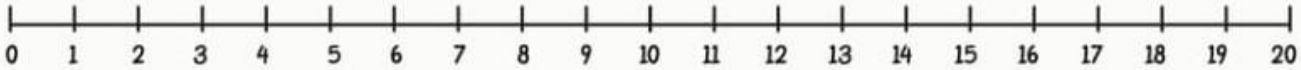

17 + 2 = ☐

7. Count the objects and write the Number and its Number Name.

Objects	Number	Number Name
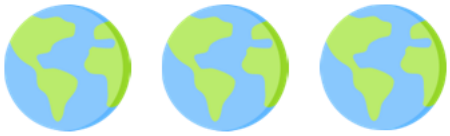		
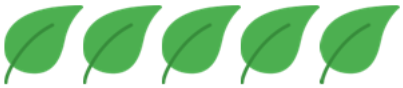		
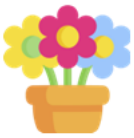		
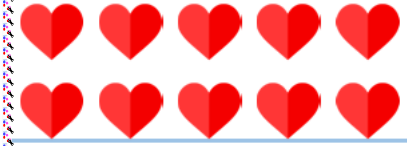		
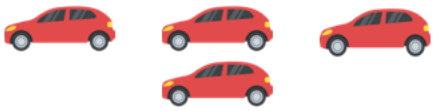		
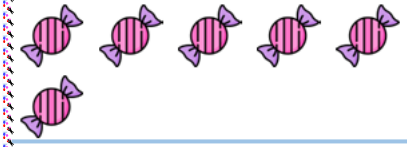		
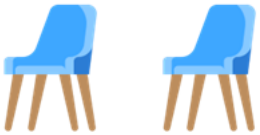		
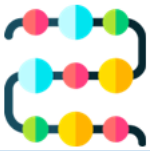		
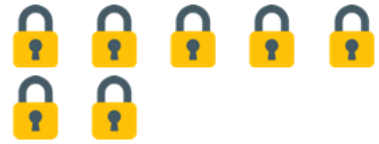		
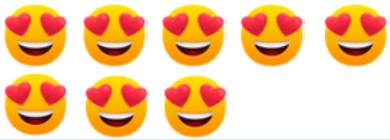		