DAV NUPPL Public School

NUPPL Township, Ghatampur, Kanpur Nagar, UP - 209206

PRACTICE SHEET-5 M A T H E M A T I C S Session: 2024-25

CLASS-LKG

NAME: ..... ROLL NO. : ..... DATE: .....

.

Q. 1 Identify each number and colour as many Animals/Birds as the given number.

5 = 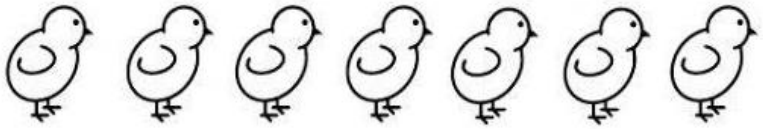

3 = 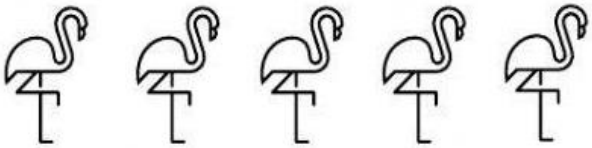

7 = 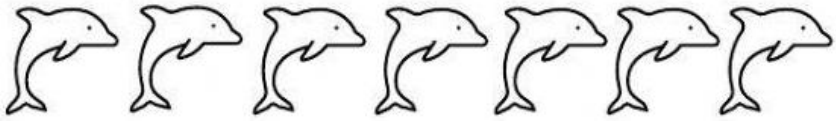

2 = 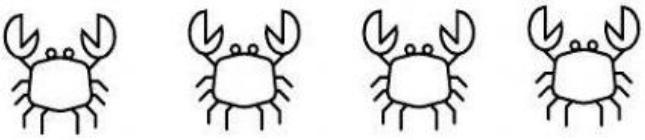

4 = 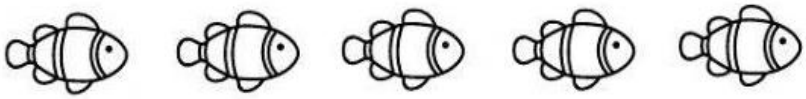

6 = 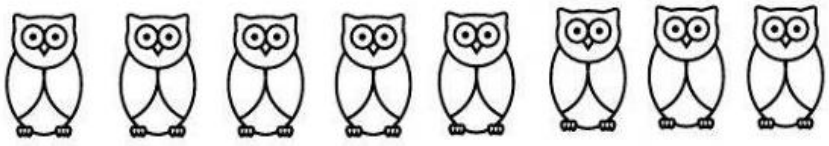

Q. 2

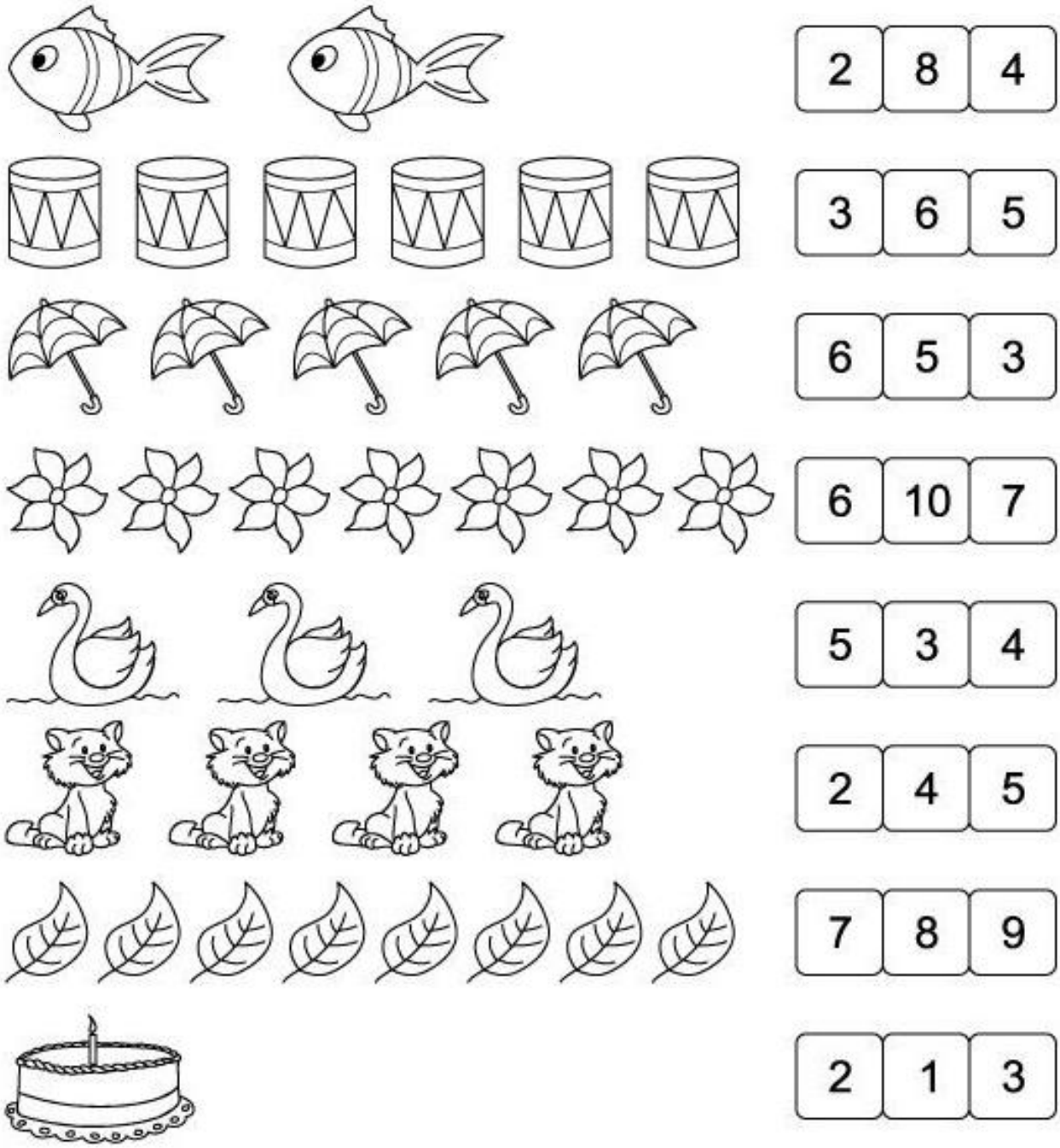

Count the number of objects and colour the correct number below.

Q.3 Draw balls according to the given number.

7	
9	

Q. 4

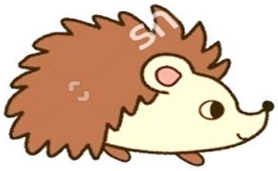

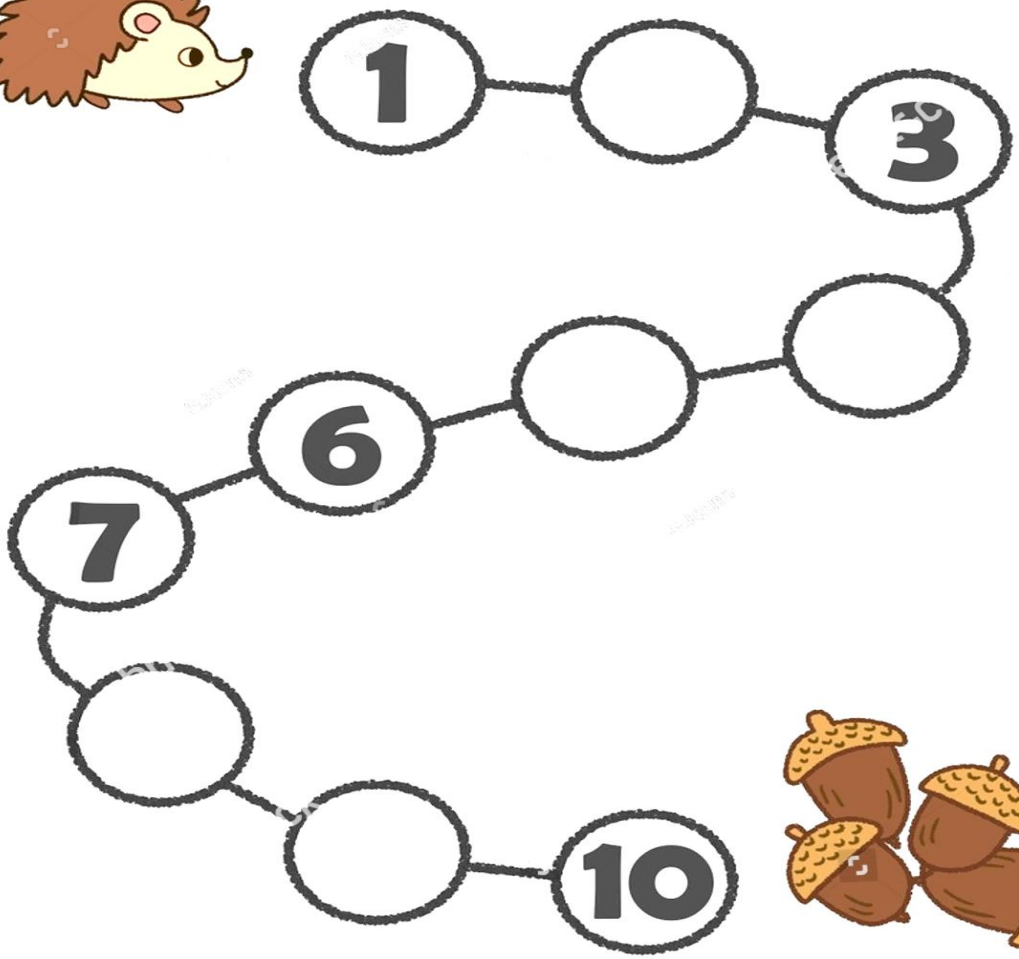

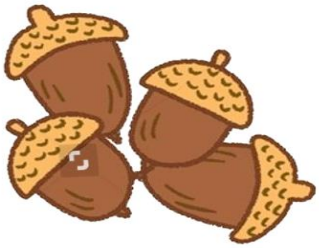

Fill in the missing numbers.

Q. 5

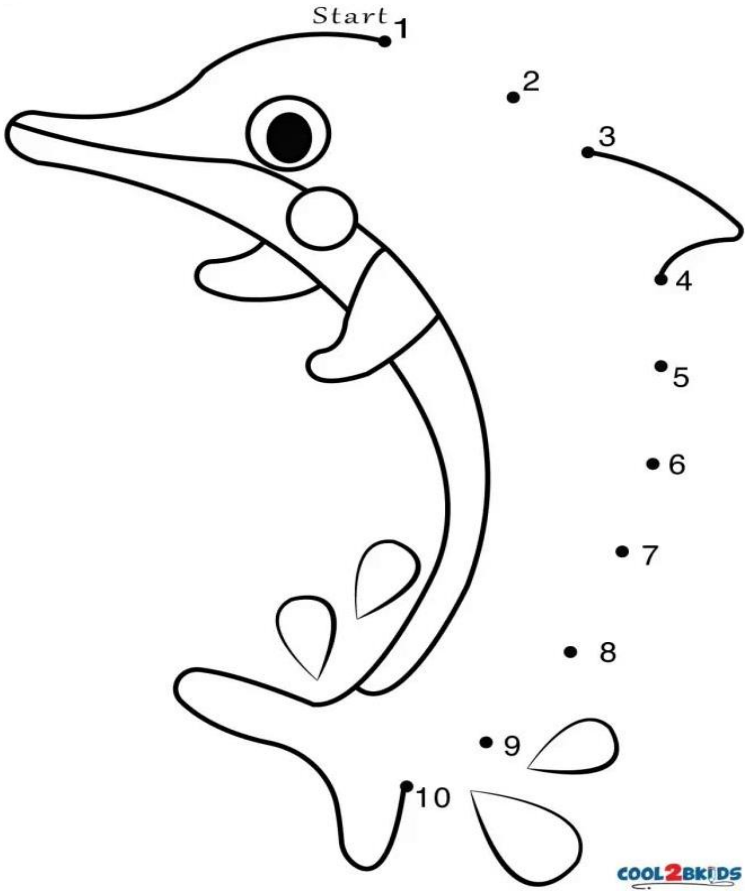

Connect the dots according to the sequence of numbers.

Q. 5

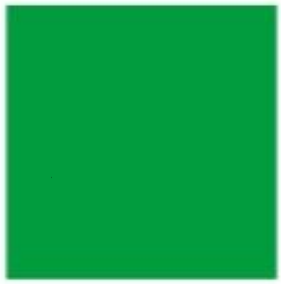

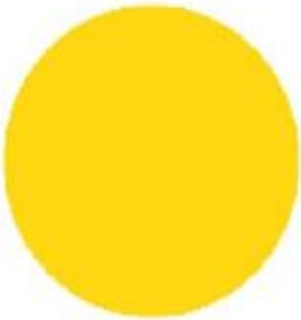

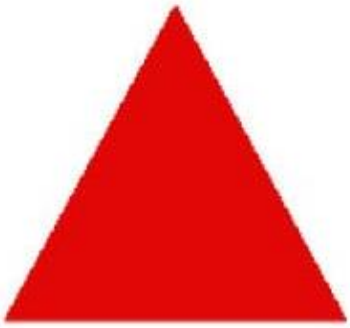

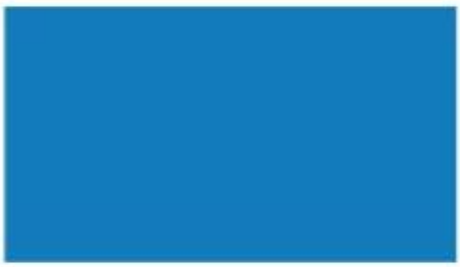

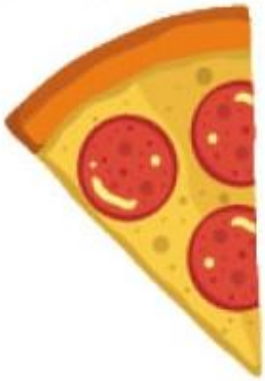

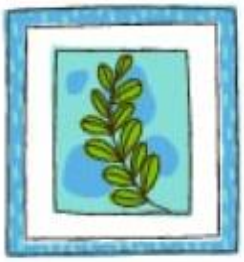

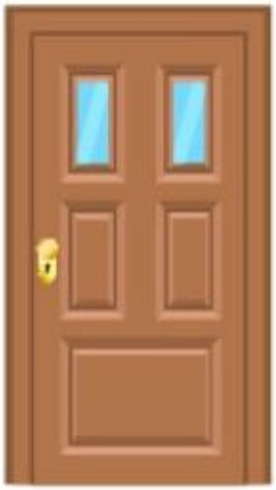

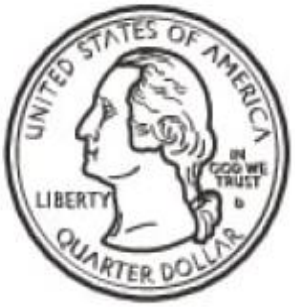

Draw a line to match each shape to its correct object.

Q. 6

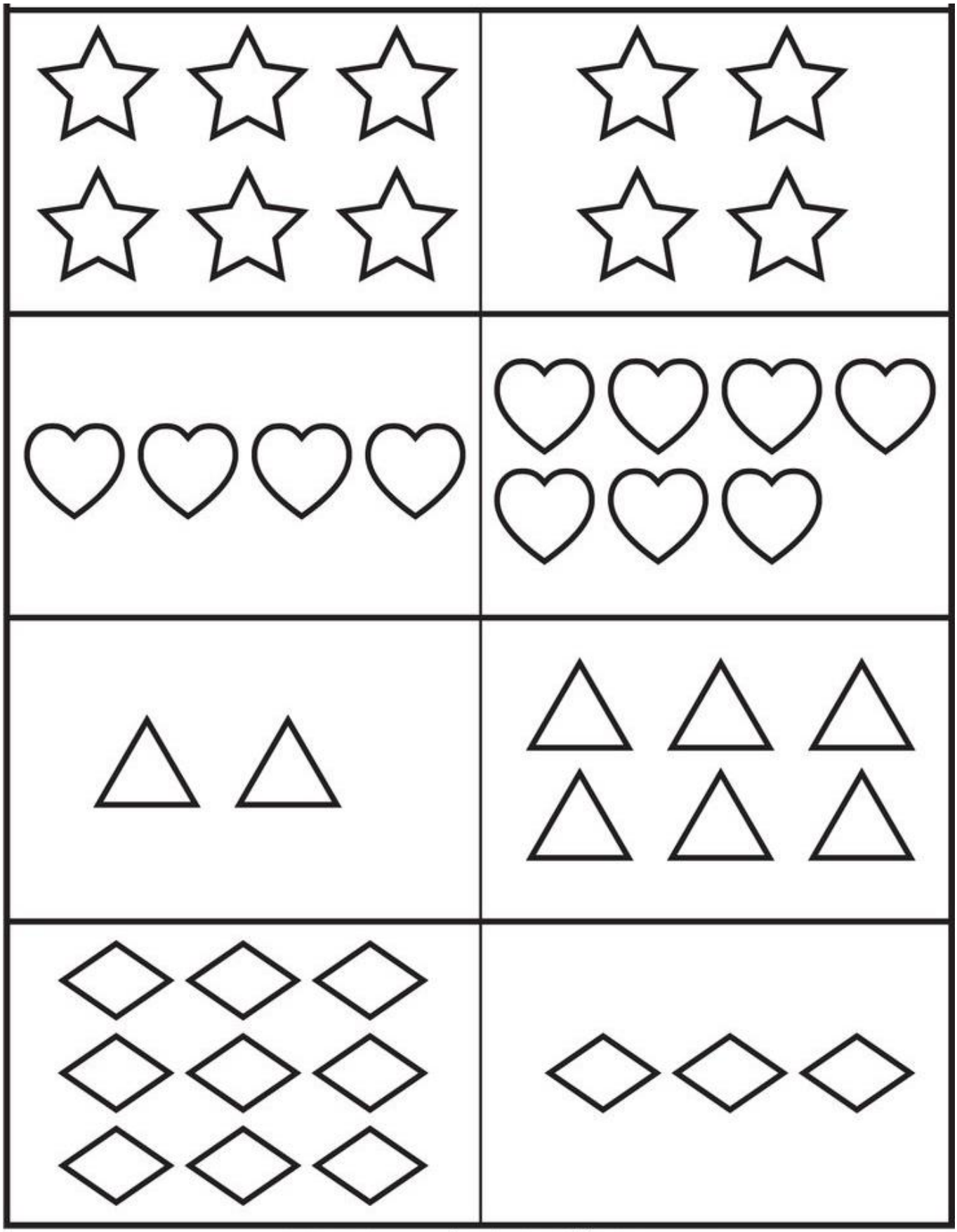

Circle the set in each row that has more objects than the other set.

Q. 8

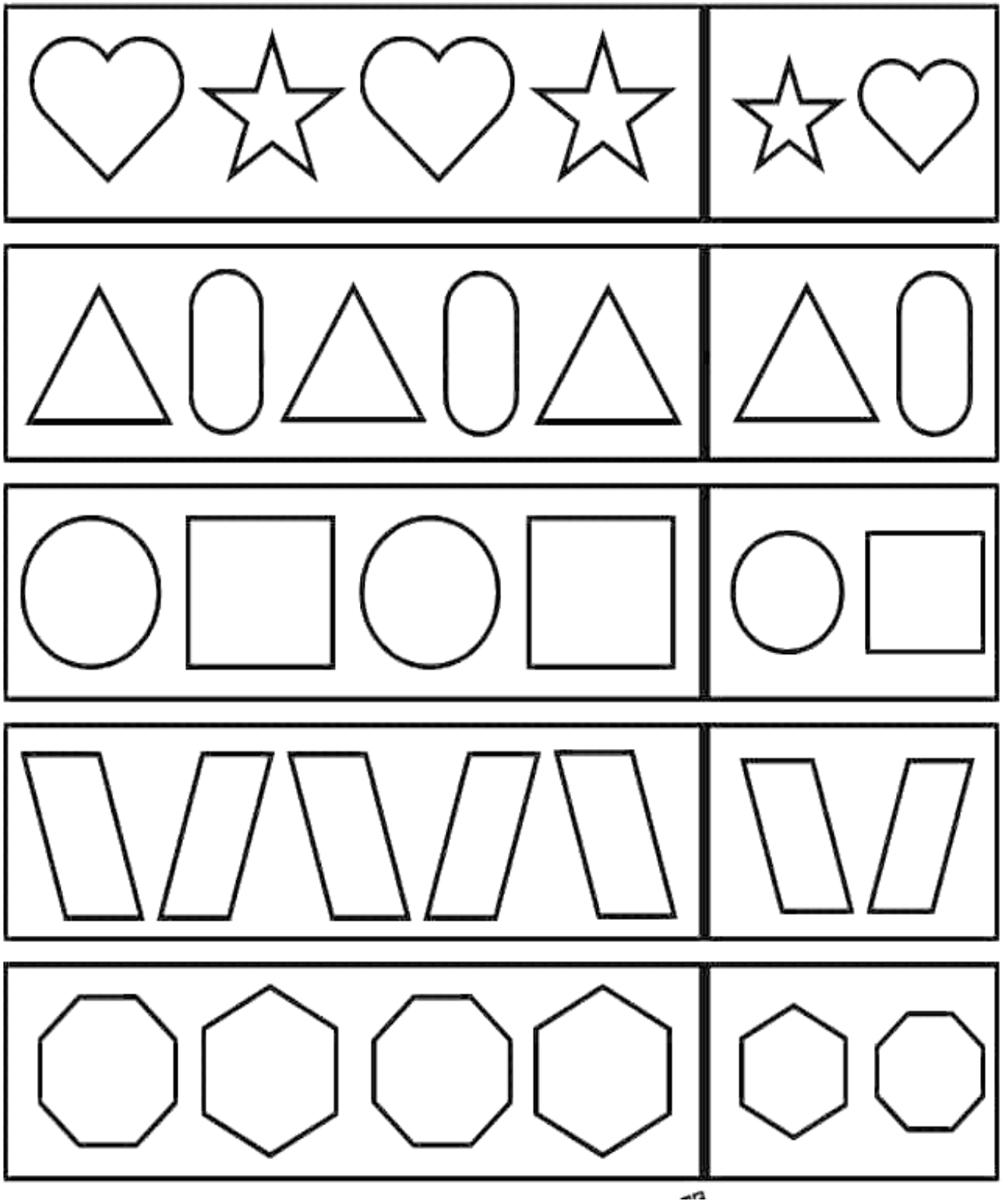

Circle the Shape that comes next in the given pattern.